DELHI PUBLIC SCHOOL,

Vasant Kunj New Delhi - 110070

website : www.dpsvasantkunj.com, email-principal@dpsvasantkunj.com

HOLIDAY HOMEWORK

CLASS – III

2025-2026

Dear Parents,

Vacation is an excellent time to learn new skills. It is a welcome break for the children to enjoy and explore things in their own way. Just the right time to let the children do some creative work.

Here are some interesting and fun-filled assignments for the children to learn and keep them occupied during the holidays. These assignments have been designed to ensure that the children enjoy and learn at the same time. To establish productive engagement during the holidays and continued academic growth, we have also designed a set of competency-based questions in English, Maths & EVS, as part of the holiday homework. The responses should be filled in the OMR sheet provided for each subject.

We encourage the students to complete the homework independently, with minimal guidance, to build confidence and ownership of their learning.

Let's work together towards the betterment of the students.

Happy Holidays!!

Warm Regards
DPS Vasant Kunj

ENGLISH

1. Complete the given sentence :

   _____ this magazine before?

   A. Do you read
   B. Are you reading
   C. Are you going to read
   D. Have you read

2. Look at the alphabetical list below:

   animals *birds* *bushes* *forest* *trees*

   Where can you place the word 'plants' in the alphabetical list ?

   A. after trees
   B. before bushes
   C. before forest
   D. between forest and trees

3. Read the paragraph and think where the narrator is in the given passage:

   Dad let me carry the basket. It was very heavy. I reached high to pick the shiniest ones I would find. I took a few bites as we walked along. When we go home with our collection, mom is going to make some pies.

   A. Orchard
   B. School
   C. Farm
   D. grocery store

4. What are the two ways to say 'I don't know' ?
   A. I'll find out.
   B. No clue.
   C. Let me check.
   D. Don't ask me.

5. Which phrase means you are confident?
   A. I have no idea.
   B. I'm sure.
   C. Beats me.
   D. No clue.

6. Which sentence shows confusion?
   A. I knew I would be selected for the play.
   B. I understand that it's difficult for you to come.
   C. I can't decide what to wear for the party.
   D. I'm certain that I will complete this project by tomorrow.

Look at the pictures and identify the action -

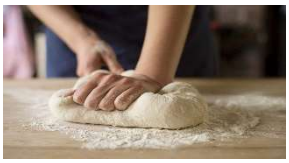

7. I'm _____ the dough.

   A. shelling

   B. scrubbing

   C. kneading

   D. smashing

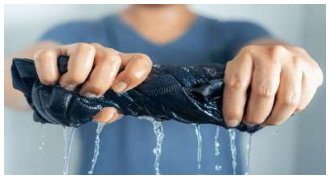

8. I am _____ the cloth.
   A. shelling
   B. scrubbing
   C. kneading
   D. wringing

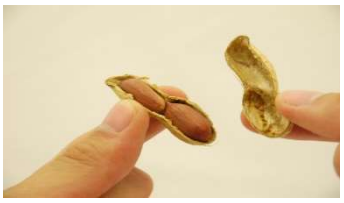

9. I am _____ the peanuts.
   A. shelling
   B. scrubbing
   C. wringing
   D. smashing

Inference Based Questions –
Read the given sentences. What does the given paragraph tell us?

10. Maggie was getting ready to walk to school. She put on her coat and grabbed her backpack. As she was leaving, her mother said, "I love you. Be careful."

    The above sentences tell us that -------
    A. Maggie is in kindergarten.
    B. Maggie is never late to school.
    C. Maggie lives close to school.
    D. Maggie is excited about going to school.

11. Hudson hurried out of the house so he wasn't late for work. He wore overalls and carried a toolbox with wrenches in it. He hopped in his truck and drove off. The truck said, "Pipe Masters''.

    The above paragraph tells us that _____
    A. Hudson is an auto mechanic.
    B. Hudson enjoys his job.
    C. Hudson works as a plumber.
    D. Hudson is a truck salesman.

12. Every Saturday, Mr. Wilson comes to our house after buying his groceries in the market. He gives us some fruits and candies. What kind of person is Mr. Wilson.
    A. Playful
    B. Arrogant
    C. Generous
    D. Grumpy

Synonyms

Identify the correct synonym (similar meanings) for each underlined word :

13. My head hurts so much, I feel <u>terrible</u> today.
    A. wonderful B. awful C. good

14. We were <u>hungry</u> after the game, so we ate pizza.
    A. happy B. full C. starving

15. The patient was <u>critically</u> ill.
    A. slightly B. seriously C. suddenly

16. Her hot dog got ruined when it fell into the <u>fire</u>.
    A. ground B. water C. flames

Antonyms (Opposites)

Identify the correct antonym (opposite) for each underlined word :

17. Jim's room is usually very <u>filthy</u>.
    A. dirty B. clean C. tidy

18. Sheela doesn't like to swim in the <u>shallow</u> end of the pool.
    A. narrow B. deep C. open

Sequencing

19. Arrange the given sentences in the logical order. Choose the sentence that you think should come first in the story.

    A. The teacher told the students to draw one of their very favourite things on it.
    B. Shiela drew a picture of a pizza with mushrooms and capsicum.
    C. Shiela wondered what she should draw, and then she had an idea.
    D. The teacher gave each student a piece of white paper shaped like a heart.

20. Choose the INCORRECT sentence
    A. Tanya has lost her pencil box.
    B. Shanaya played piano everyday.
    C. I like reading books.
    D. My favourite subject is English.

Fill in the blanks with the correct option

21. I've got an exam tomorrow. I am really _____. It is my worst subject.
    A. excited B. nervous

22. I'm sorry, can you _____ me of your sister's name again?
    A. remember B. remind

23. She _____ down the stairs but managed not to drop anything.
    A. fell B. felt

24. '_____ me again what you did today.'
    A. say B. tell

25. I've had such a long _____. The raffic was terrible.
    A. journey B. travel

26. My mom is making my favorite _____. I usually have_____ for breakfast. I prefer to take a _____ meal.
    A. lunch, cereals, all
    B. cereals, lunch, balanced
    C. lunch, cereals, balanced
    D. cereals, all, balanced

Complete the conversations given below.

27. Joseph – How often do buses go to school?

    Mary - _____ ten minutes
    A. At
    B. All
    C. Each
    D. Every

28. Doctor – Are you taking the medicines recommended to you on time?

Patient – "_____"

A. No, I don't want to take the medicine.

B. I don't care.

C. Why should I take medicine?

D. Yes doctor, I am taking medicine on time.

29. Geetha: Hello! I am Puja. What is your name?

Rina: _____

A. Hello! I am Rina.

B. Hello! I am going home.

C. Let us go home.

D. Hello! Yes Rina.

30. Complete the sentence with the correct spelling of the word.

The bear went over the _____.

A. mountan

B. mountain

C. mountane

D. mantain

31.

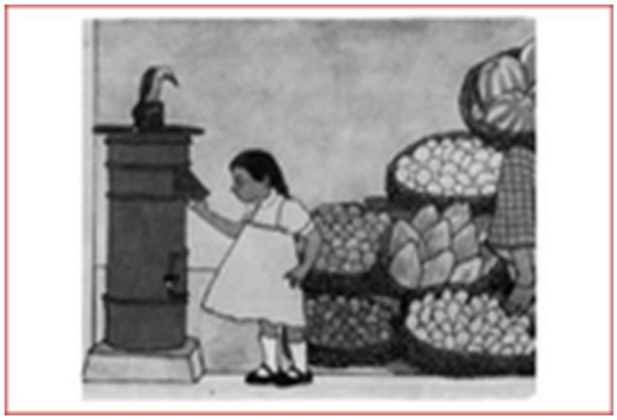

Choose the sentences to match the picture:

A. The girl is posting a letter.
A crow is looking at her.

B. The girl is looking at the crow.
The crow is posting a letter.

C. The girl is buying vegetables.
There is a post box.

D. The crow is buying vegetables.
The girl is posting a letter.

32. We're having halwa for _____. Camels are used for transport in the _____

A. desert, dessert

B. dessert, dessert

C. dessert, desert

D. deserrt, desert

33. Read the sentences and identify which option has only verbs in it?

Oscar had a green colour football, which he used to carry to the park. Now he is not able to find it since last evening.

A. green, carry

B. had, park

C. find, since

D. carry, find

34. Identify the adjective in this sentence: 'The tall boy won the race.'

A. Boy

B. Tall

C. Won

D. Race

35. Choose the correct question word: ___ is your best friend?

A. What

B. Who

C. Why

D. When

36. Pick the correct contraction for 'do not'.

A. don't

B. do'nt

C. dont

D. doesn't

37.Choose the word that best complete the relationship.

SHIRT is to WEAR as NOTEBOOK is to _____.

A. PAPER

B. WRITE

C. PAGE

D. LINE

38. Complete the sentence with the correct word:

After my father found out that I had broken the bat, he was _____.

A. angry

B. jealous

C. frightened

D. happy

39. Identify the correct proverb from the following options:

A. A tree is known by its color.

B. A tree is known by its leaves.

C. A tree is known by its fruit.

D. A tree is known by its roots.

40. Choose the best response in the given situation.

Situation: You have to introduce a friend to another.

Response: _____

A. Don't you know him?

B. Meet my friend…

C. I'm honoured to introduce…

D. Hey! tell about yourself

41. Which one is a correct pair of rhyming words?

A. Cat - Dog

B. Moon - Spoon

C. Tree - Rock

D. Chair – Pen

42. Choose the odd pair.

A. Engineer: Bridge

B. Teacher: Football

C. Patient: Medicine

D. Car : Driver

43. Find the correct homophone pair.

A. See - Sea

B. Right – Write

C. Pair - Pear

D. All of the above

44. Which word means the same as 'tiny'?

A. huge

B. small

C. fast

D. tall

45. Choose the sentence with a preposition :

A. She is smart.

B. The book is on the table.

C. He runs fast.

D. It is raining.

46. Identify the correct pronoun to replace 'Rita and I':

A. She

B. Me

C. We

D. He

47. In which word is the “th” sound same as it is in the “teeth”?

A. though

B. the

C. thank

D. them

48. Find the misspelled word:

A. Elephant

B. School

C. Frend

D. Garden

49. What does this sentence convey? ‘What a beautiful garden!’

A. anger

B. sorrow

C. disbelief

D. excitement

50. Choose the best title for this short story:

"*Once there was a little bird who couldn't fly. Every day, she watched the other birds. One day, she flapped her wings harder and finally soared into the sky.*"

A. The Sky Bird

B. Learning to Fly

C. A Day in the Forest

D. The Angry Bird

OMR Answer Sheet (ENGLISH)

Name of Student: _____

Class: _____ Section: _____ Subject: _____

1. Ⓐ Ⓑ Ⓒ Ⓓ	17. Ⓐ Ⓑ Ⓒ Ⓓ	34. Ⓐ Ⓑ Ⓒ Ⓓ
2. Ⓐ Ⓑ Ⓒ Ⓓ	18. Ⓐ Ⓑ Ⓒ Ⓓ	35. Ⓐ Ⓑ Ⓒ Ⓓ
3. Ⓐ Ⓑ Ⓒ Ⓓ	19. Ⓐ Ⓑ Ⓒ Ⓓ	36. Ⓐ Ⓑ Ⓒ Ⓓ
4. Ⓐ Ⓑ Ⓒ Ⓓ	20. Ⓐ Ⓑ Ⓒ Ⓓ	37. Ⓐ Ⓑ Ⓒ Ⓓ
5. Ⓐ Ⓑ Ⓒ Ⓓ	21. Ⓐ Ⓑ Ⓒ Ⓓ	38. Ⓐ Ⓑ Ⓒ Ⓓ
6. Ⓐ Ⓑ Ⓒ Ⓓ	22. Ⓐ Ⓑ Ⓒ Ⓓ	39. Ⓐ Ⓑ Ⓒ Ⓓ
7. Ⓐ Ⓑ Ⓒ Ⓓ	23. Ⓐ Ⓑ Ⓒ Ⓓ	40. Ⓐ Ⓑ Ⓒ Ⓓ
8. Ⓐ Ⓑ Ⓒ Ⓓ	24. Ⓐ Ⓑ Ⓒ Ⓓ	41. Ⓐ Ⓑ Ⓒ Ⓓ
9. Ⓐ Ⓑ Ⓒ Ⓓ	25. Ⓐ Ⓑ Ⓒ Ⓓ	42. Ⓐ Ⓑ Ⓒ Ⓓ
10. Ⓐ Ⓑ Ⓒ Ⓓ	26. Ⓐ Ⓑ Ⓒ Ⓓ	43. Ⓐ Ⓑ Ⓒ Ⓓ
11. Ⓐ Ⓑ Ⓒ Ⓓ	27. Ⓐ Ⓑ Ⓒ Ⓓ	44. Ⓐ Ⓑ Ⓒ Ⓓ
12. Ⓐ Ⓑ Ⓒ Ⓓ	28. Ⓐ Ⓑ Ⓒ Ⓓ	45. Ⓐ Ⓑ Ⓒ Ⓓ
13. Ⓐ Ⓑ Ⓒ Ⓓ	29. Ⓐ Ⓑ Ⓒ Ⓓ	46. Ⓐ Ⓑ Ⓒ Ⓓ
14. Ⓐ Ⓑ Ⓒ Ⓓ	30. Ⓐ Ⓑ Ⓒ Ⓓ	47. Ⓐ Ⓑ Ⓒ Ⓓ
15. Ⓐ Ⓑ Ⓒ Ⓓ	31. Ⓐ Ⓑ Ⓒ Ⓓ	48. Ⓐ Ⓑ Ⓒ Ⓓ
16. Ⓐ Ⓑ Ⓒ Ⓓ	32. Ⓐ Ⓑ Ⓒ Ⓓ	49. Ⓐ Ⓑ Ⓒ Ⓓ
	33. Ⓐ Ⓑ Ⓒ Ⓓ	50. Ⓐ Ⓑ Ⓒ Ⓓ

HINDI

ग्रीष्मकालीन अवकाश में,

बच्चों करो कुछ अनोखा,

खेल-खेल में हिंदी सीखो,

जैसे मस्ती की पाठशाला।

प्यारे बच्चों, अपनी प्रतिभा को निखारने का सबसे सुंदर समय है ग्रीष्मकालीन अवकाश। आइए बच्चों, हिन्दी भाषा से मित्रता करते हुए खेल-खेल में और मस्ती के साथ हम विभिन्न गतिविधियों के माध्यम से अपने समय का सदुपयोग करते हैं।

1. नैतिक मूल्यों का इंद्रधनुष -

नैतिक मूल्य भविष्य को उज्ज्वल बनाने में बहुत ही महत्त्वपूर्ण भूमिका निभाते हैं। इसीलिए किसी एक नैतिक मूल्यों पर आधारित कहानी को पढ़िए और उसका चित्र सहित कोलाज़ बनाइए।

2. प्रकृति से मित्रता -

प्रकृति हमारी सच्ची मित्र है, जो हमें बिना माँगे ही बहुत कुछ देती है । प्रकृति के इस उत्सव को समझते हुए अपनी पाठ्यपुस्तक वीणा से पाठ - प्रकृति पर्व का सुलेख अपनी हिन्दी सुलेख कॉपी में लिखिए।

MATHS

1. The "Tigers" scored more points than the "Dolphins" but fewer points than the "Eagles". Which team scored the most points?

   (A) The Dolphins (B) The Eagles

   (C) The Tigers (D) Both Tigers and Dolphins

2. Yesterday was Thursday. What day is tomorrow?

   (A) Wednesday (B) Friday

   (C) Saturday (D) Sunday

3. Look at these numbers: 57, 86, 71, 76

Which two numbers have a sum of 143?

(A) 86 and 76 (B) 71 and 76

(C) 57 and 86 (D) 57 and 76

4. Pia put 70 cups in the first stack, 80 cups in the second stack, and 90 cups in the third stack. If this pattern continues, how many cups will Pia put in the fifth stack?

(A) 100 (B) 108

(C) 106 (D) 110

5. If a month ends on a Wednesday, on what day does the next month begin?

(A) Thursday (B) Monday

(C) Wednesday (D) Tuesday

6. What is the missing number that makes the number sentence true ?

? + 192 + 78 = 330

(A) 60 (B) 70

(C) 58 (D) 59

7. **Look at the given pattern :** 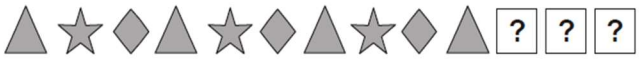

Which is the missing part ?

(A) 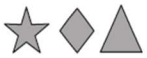 **(B)** 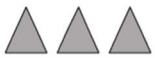 **(C)** 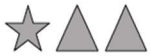 **(D)** 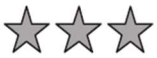

8.

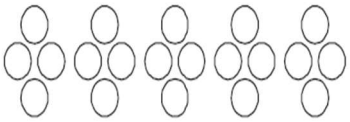

Which number sentence matches the given picture ?

(A) 4 + 5 **(B)** 5 – 4

(C) 4 × 5 **(D)** 20 × 5

9. There are 11 boys and 19 girls in a class. 1 boy and 3 girls are absent from school today. How many students are present ?

(A) 22 (B) 26

(C) 28 (D) 30

10. Ritik has 30 eggs. He has 2 empty egg cartons that can hold 9 eggs per carton. How many eggs are left with him ?

(A) 6 (B) 12

(C) 18 (D) 15

11. Which sign should be placed in the blank ?

(192 ___ 8) - 12 = 188

(A) + (B) –

(C) × (D) None of these

12. I am greater than 260 but less than 290. When you add my first and third digits you will get 9. Which number am I ?

(A) 277 (B) 257

(C) 279 (D) 269

13. Which one of the following is true ?

(A) 1049 = 100 + 49 (B) 6745 = 7000 – 255

(C) 8465 = 8000 + 400 + 56 (D) 5489 = 2000 – 489

14.

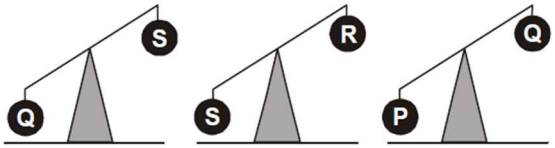

Which ball is the lightest in the given three figures ?

(A) P

(B) Q

(C) R

(D) S

15.

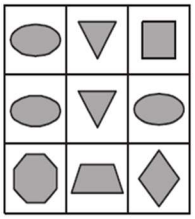

In the given picture grid which of the following options describes the position of ■ ?

(A) Top centre

(B) Top left

(C) Top right

(D) Centre left

16.

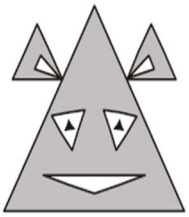

There are _____ triangles in the given figure.

(A) 8

(B) 9

(C) 10

(D) 11

17. **What is the digit missing from the box?**

$$\begin{array}{r} 9\ 8\ 5\ 7 \\ -\ 7\ 9\ \boxed{?}\ 8 \\ \hline 1\ 8\ 7\ 9 \\ \hline \end{array}$$

(A) 6 **(B)** 8

(C) 7 **(D)** 9

18.

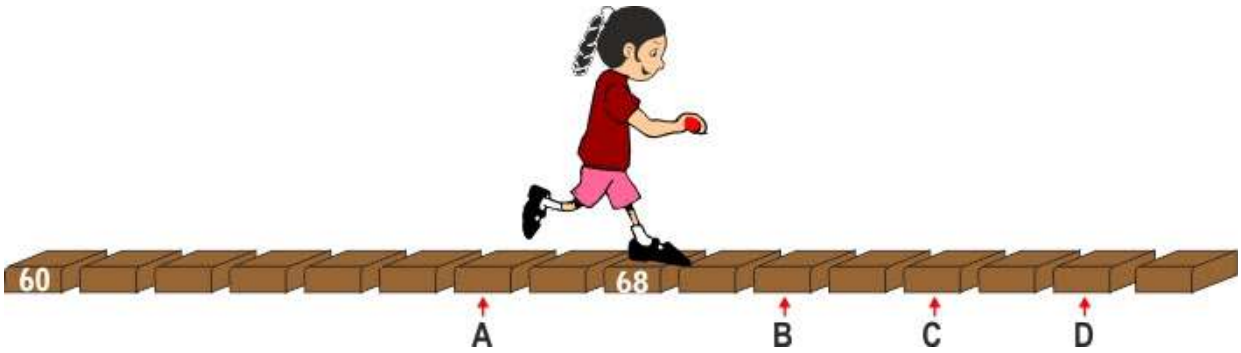

Mona is in her garden jumping on stones.

If Mona is on the 68th stone, which of the following is the 72nd stone?

(A) A (B) B

(C) C (D) D

19. **There are 1050 strawberries in carton P and 258 more strawberries in carton Q than in carton P. How many total strawberries are there in both the cartons?**

A. 2100 B. 2358 C. 1308 D. 2448

20. **Nisha is taller than Vani and Vani is taller than Pihu. Aarti is taller than Nisha. Who among the following is the SHORTEST?**

A. Pihu B. Vani C. Nisha D. Aarti

21. **Which of the following figures does NOT belong to Group (X)?**

A. 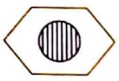

B. 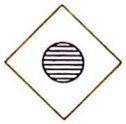

C. 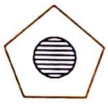

D. 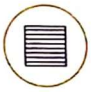

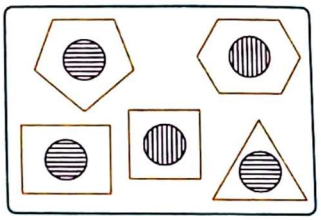

Group X

22. **Which of the following options shows the numbers arranged in descending order?**

A. 758, 652, 358, 419
B. 358, 419, 652, 758
C. 758, 652, 419, 358
D. 419, 652, 358, 758

23.

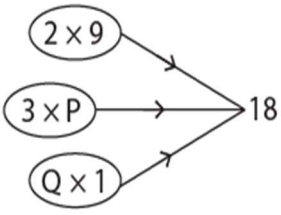

Study the given number bond carefully. Find the value of P + Q.

(A) 30
(B) 18
(C) 28
(D) 24

24. Which of these is NOT EQUAL to 28?

(A) 28 + 0 (B) 29 -1
(C) 4 × 7 (D) 28 × 0

25.

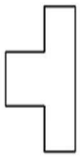

Which of the following figures is similar to the given figure ?

(A) 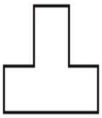

(B) 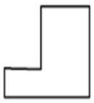

(C) 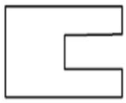

(D) 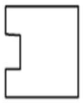

26. The table shows the number of marbles collected by Jay each day.

Day	Monday	Tuesday	Wednesday	Thursday	Friday	Saturday	Sunday
No. of marbles	5	9	?	17	21	25	29

If the pattern in the table continues, how many marbles he will collect on Wednesday?

(A) 19 (B) 15

(C) 10 (D) 13

27. Arjun eats 1 orange, 3 apples and 4 bananas every day. How many fruits does he eat in a week?

(A) 45 (B) 34

(C) 56 (D) 67

28.

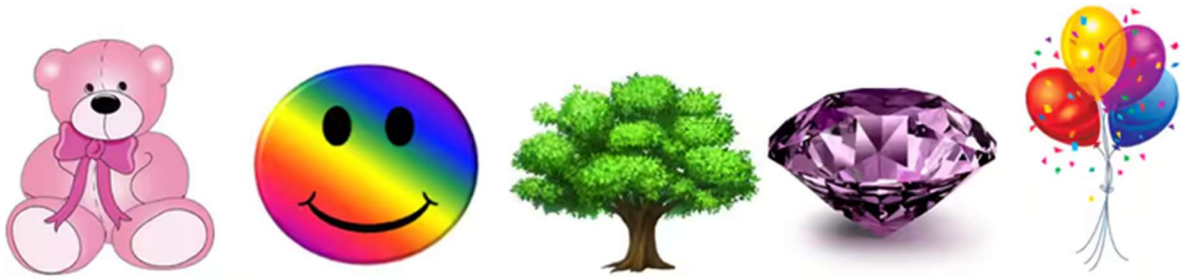

The first five shapes in a pattern are shown below.

If the pattern continues to repeat in the same way, what will be the 7th shape in the pattern

(A) 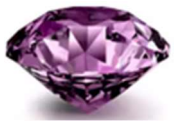

(B) 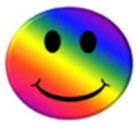

(C) 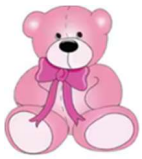

(D) 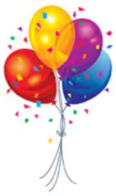

29.

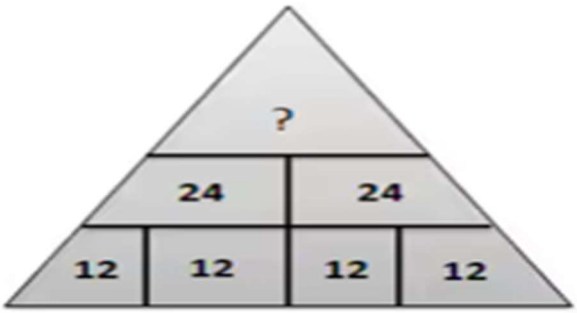

Find the missing number.

(A) 12 (B) 42 (C) 48 (D) 24

30.

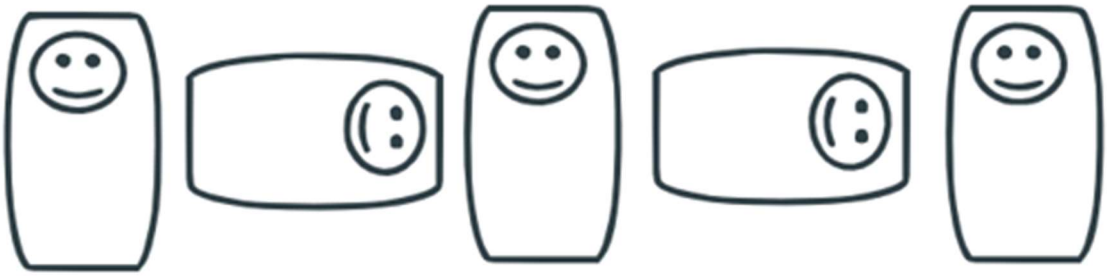

Look at this pattern of shapes.

Which of these shows the same kind of pattern?

(A) 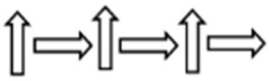

(B) 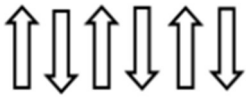

(C) 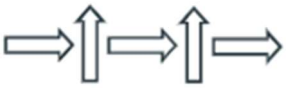

(D) 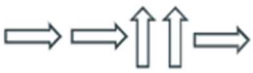

31.

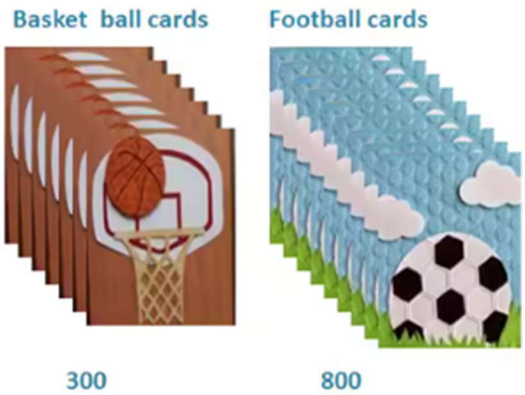

Anju has 300 basketball cards and 800 football cards.

How many more football cards than basketball cards does she have?

(A) 100 (B) 500 (C) 300 (D) 200

32. Look at the number sentence below.

$\square + 67 = 210$

Which number will come in $\square$?

(A) 247 (B) 143 (C) 188 (D) 177

33. Find the missing number in the following addition?

$$\begin{array}{r} 2\ 3\ 8 \\ +\ 1\ 9\ 4 \\ \hline \boxed{4\ 3\ \square} \end{array}$$

(A) $\square = 2$ (B) $\square = 3$

(C) $\square = 4$ (D) $\square = 1$

34.

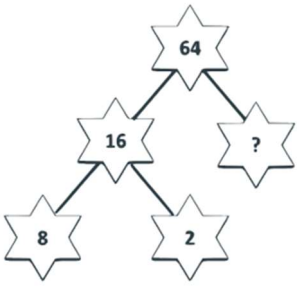

Find the missing number.

(A) 6 (B) 2 (C) 8 (D) 4

35. Four jars of different shapes are filled with water upto the same height as shown.

Which of them has the LEAST amount of water in it?

(A) 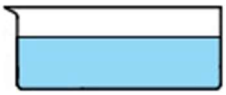 (B) 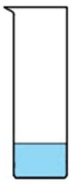 (C) 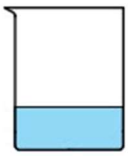 (D) 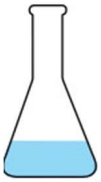

36.

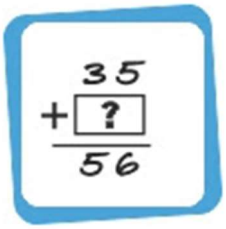

A number added to 35 gives 56. What is the number?

(A) 12 (B) 20 (C) 21 (D) 91

37.

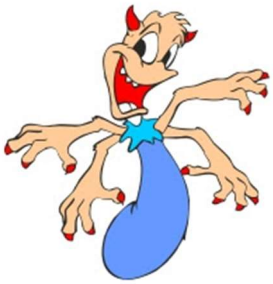

Look at this monster.

How would you count the total number of hands on 15 such monsters?

(A) 15 + 4 (B) 15 – 4 (C) 4 + 15 (D) 4 x 15

38. A tailor has to put 5 buttons on a shirt. How many buttons will he need for 12 shirts?

(A) 12 + 5 (B) 12 x 5

(C) 5 + 5 + 5 + 5 +5 (D) 12 x 12 x 12 x 12 x 12

39. Which of the following is the same as 4 + 50 – 3?

(A) 40 + 5 – 3 (B) 90 – 3 (C) 4 + 20 (D) 1 + 50

40.

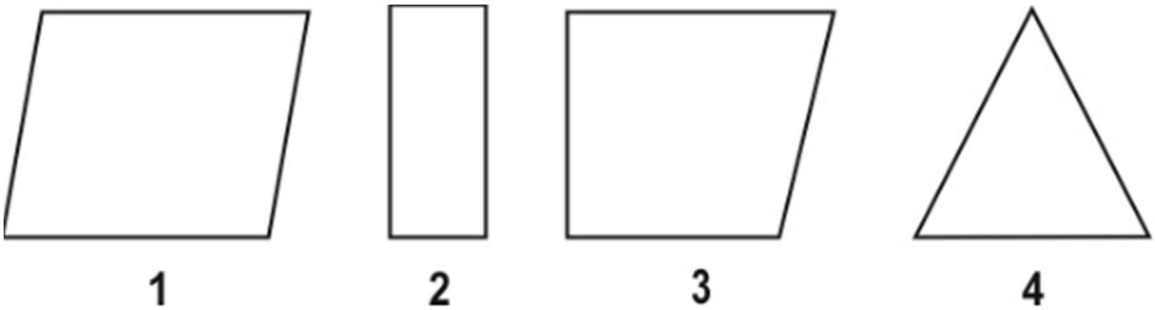

Ria is trying to draw rectangles.

Which of these shapes is really a rectangle?

(A) 1 (B) 2 (C) 3 (D) 4

41. ★ = 9

Which of the following is true?

(A) ★ = 1 + 9 (B) ★ = 2 + 7

(C) ★ = 4 × 5 (D) ★ = 2 + 8

42. 5 × □ = 5

Which of these can come in □?

(A) 1 (B) 2 (C) 5 (D) 0

43.

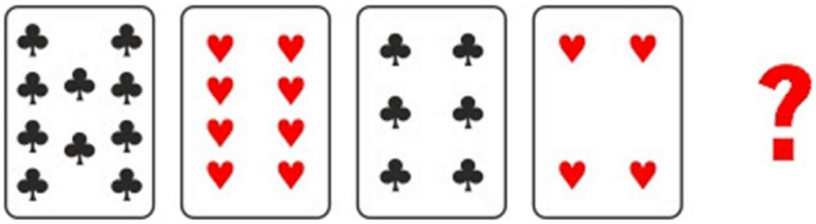

Look at the card pattern below.

Which of the following should be the next card in this pattern?

(A) 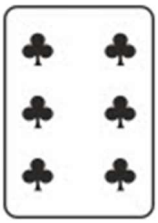 (B) 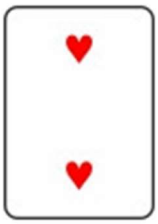 (C) 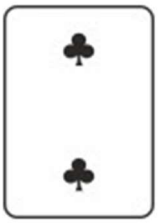 (D) 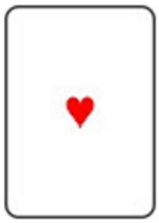

44.

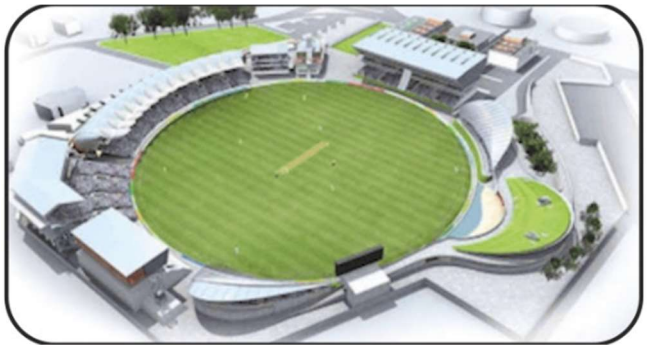

Shown here is a view of a cricket ground.

What can be said about the shape of this cricket ground?

(A) It is like a square (B) It is like a rectangle

(C) It is like a circle (D) It is like a triangle

45.

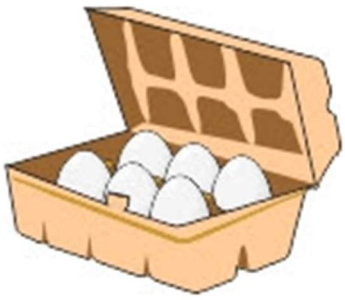

A shopkeeper sells eggs in tray of 6 eggs as shown in an image below.

If I want 30 eggs, how many such trays should I ask for?

(A) 5 (B) 6 (C) 24 (D) 30

46. Where will the hands of the clock be at 12:30?

(A) 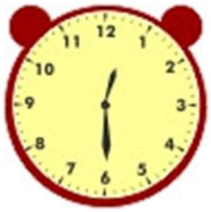

(B) 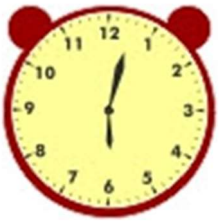

(C) 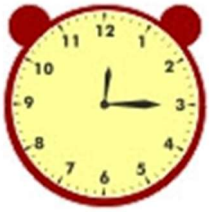

(D) 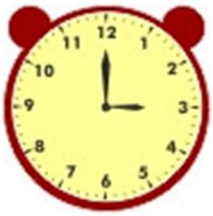

47.

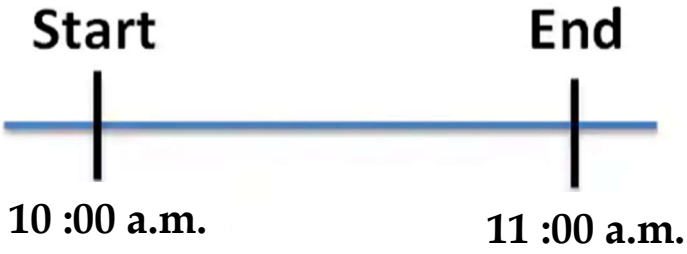

The diagram shows a time line.

Find the duration between start and end time.

(A) 2 hours (B) 1 hour (C) 3 hours (D) 4 hours

48.

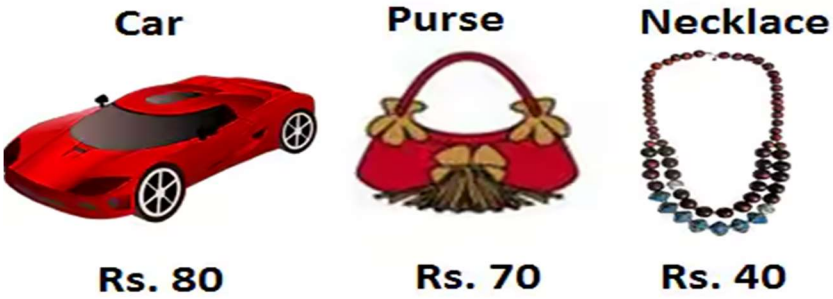

Harvi goes to mall with Rs. 120 and saw the following offer. Which of the following she can take so that no amount is left with her?

(A) Purse and Car (B) Car and Necklace

(C) Necklace and Purse (D) Car, Purse and Necklace

49.

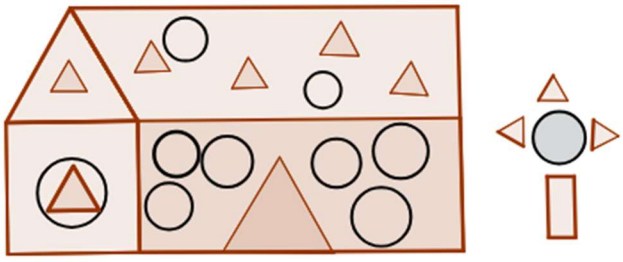

How many circles are there in the given figure?

(A) 17 (B) 10 (C) 14 (D) 15

50.

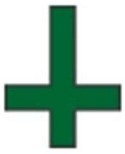

Look at this shape.

What will this shape look like when turned?

(A) 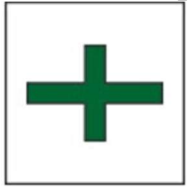

(B) 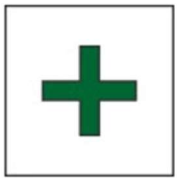

(C) 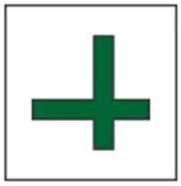

(D) 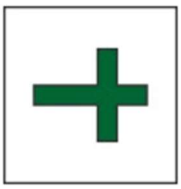

OMR Answer Sheet (MATHS)

Name of Student: _____

Class: _____ Section: _____ Subject: _____

1. Ⓐ Ⓑ Ⓒ Ⓓ	17. Ⓐ Ⓑ Ⓒ Ⓓ	34. Ⓐ Ⓑ Ⓒ Ⓓ
2. Ⓐ Ⓑ Ⓒ Ⓓ	18. Ⓐ Ⓑ Ⓒ Ⓓ	35. Ⓐ Ⓑ Ⓒ Ⓓ
3. Ⓐ Ⓑ Ⓒ Ⓓ	19. Ⓐ Ⓑ Ⓒ Ⓓ	36. Ⓐ Ⓑ Ⓒ Ⓓ
4. Ⓐ Ⓑ Ⓒ Ⓓ	20. Ⓐ Ⓑ Ⓒ Ⓓ	37. Ⓐ Ⓑ Ⓒ Ⓓ
5. Ⓐ Ⓑ Ⓒ Ⓓ	21. Ⓐ Ⓑ Ⓒ Ⓓ	38. Ⓐ Ⓑ Ⓒ Ⓓ
6. Ⓐ Ⓑ Ⓒ Ⓓ	22. Ⓐ Ⓑ Ⓒ Ⓓ	39. Ⓐ Ⓑ Ⓒ Ⓓ
7. Ⓐ Ⓑ Ⓒ Ⓓ	23. Ⓐ Ⓑ Ⓒ Ⓓ	40. Ⓐ Ⓑ Ⓒ Ⓓ
8. Ⓐ Ⓑ Ⓒ Ⓓ	24. Ⓐ Ⓑ Ⓒ Ⓓ	41. Ⓐ Ⓑ Ⓒ Ⓓ
9. Ⓐ Ⓑ Ⓒ Ⓓ	25. Ⓐ Ⓑ Ⓒ Ⓓ	42. Ⓐ Ⓑ Ⓒ Ⓓ
10. Ⓐ Ⓑ Ⓒ Ⓓ	26. Ⓐ Ⓑ Ⓒ Ⓓ	43. Ⓐ Ⓑ Ⓒ Ⓓ
11. Ⓐ Ⓑ Ⓒ Ⓓ	27. Ⓐ Ⓑ Ⓒ Ⓓ	44. Ⓐ Ⓑ Ⓒ Ⓓ
12. Ⓐ Ⓑ Ⓒ Ⓓ	28. Ⓐ Ⓑ Ⓒ Ⓓ	45. Ⓐ Ⓑ Ⓒ Ⓓ
13. Ⓐ Ⓑ Ⓒ Ⓓ	29. Ⓐ Ⓑ Ⓒ Ⓓ	46. Ⓐ Ⓑ Ⓒ Ⓓ
14. Ⓐ Ⓑ Ⓒ Ⓓ	30. Ⓐ Ⓑ Ⓒ Ⓓ	47. Ⓐ Ⓑ Ⓒ Ⓓ
15. Ⓐ Ⓑ Ⓒ Ⓓ	31. Ⓐ Ⓑ Ⓒ Ⓓ	48. Ⓐ Ⓑ Ⓒ Ⓓ
16. Ⓐ Ⓑ Ⓒ Ⓓ	32. Ⓐ Ⓑ Ⓒ Ⓓ	49. Ⓐ Ⓑ Ⓒ Ⓓ
	33. Ⓐ Ⓑ Ⓒ Ⓓ	50. Ⓐ Ⓑ Ⓒ Ⓓ

EVS

1. Look at these objects.

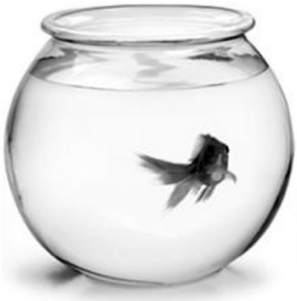

Fish bowl

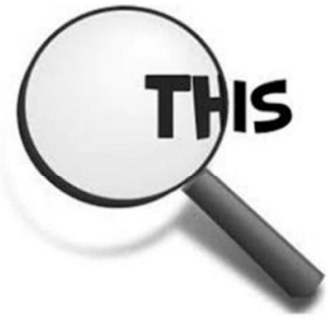

Magnifying glass

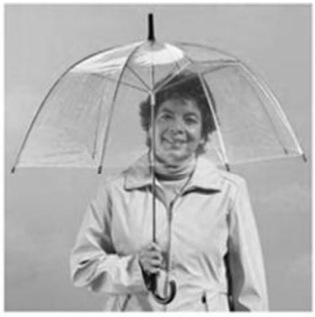

Bubble umbrella

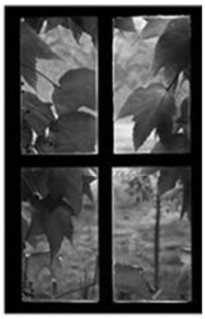

Window panes

Which of the following is true for ALL these objects?

A. They allow light to pass through.
B. They are only used indoors.
C. They're Round in shape.
D. They're Made of Glass.

2. Which of these is true about birds?

A. All birds live in trees.
B. Some birds CANNOT fly.
C. All birds eat only grains and seeds.
D. Some birds do not have feathers.

3. When it becomes heavy, it gets relaxed by releasing water droplets out of it in the form of rain?

A. Cloud
B. Sun
C. Wind
D. Star

4. Which one of the following involves all the three states of matter?

A. Food chain
B. Food web
C. Water cycle
D. Forest cycle

5.

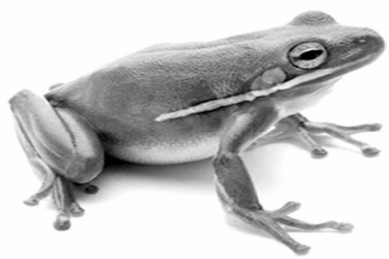

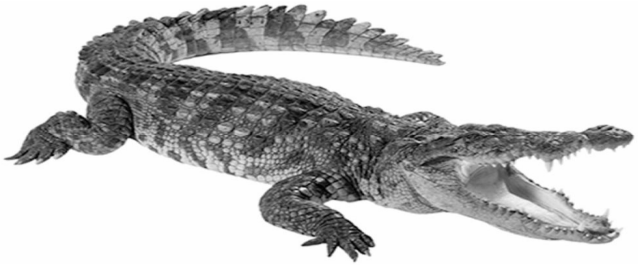

Look at the animals shown in the picture.

A. They Eat Plants for food.

B. They grow to the same size.

C. They Move in the same manner.

D. They can live both in water and on land.

6. Which of these hands moves the FASTEST in a clock?

A. The hour hand

B. The minute hand

C. the second hand

D. All move at the same speed

7. Arwin lives near river side. Every day he throws kitchen wastes in the river. Unknowingly he is polluting which of the following resources?

A. Air

B. Water

C. Soil

D. All of these

8. Which of the following kind of houses is most effective in a place that is very hot and dry?

A. A house made of bricks and mortar

B. A house made up of ice

C. A house made up of day and thatch or coconut branches

D. All of these

9.

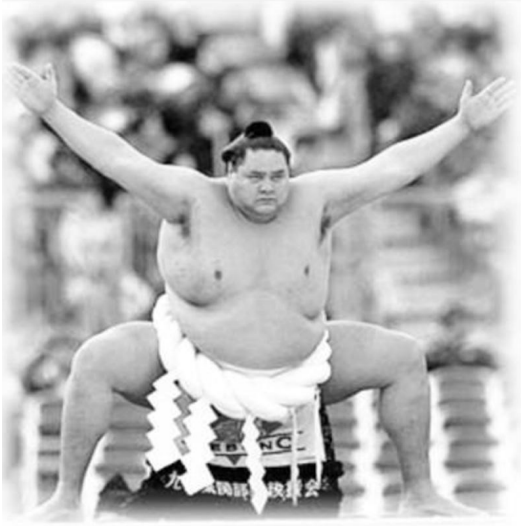

Shown here is a Sumo wrestler from Japan.

A. 50Kg

B. 150Kg

C. 750Kg

D. 1000Kg

10.

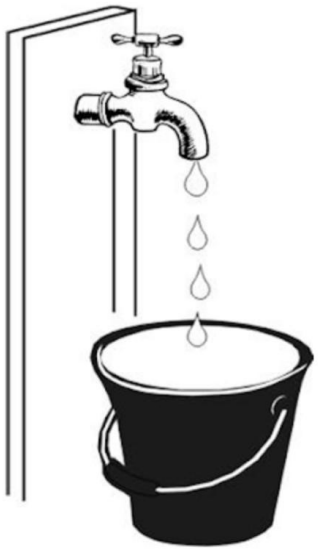

A tap in Vishnu's house was leaking slowly. So, he kept an empty bucket under it.

A. 5 seconds

B. 1 minute

C. 3 minutes

D. 2 hours

11. Shriram and Kabir were cycling one morning.
Shriram saw the Sun on his LEFT while Kabir saw it on his RIGHT.

Based on this, which of the following statements is true?
A. They were riding towards each other.
B. They were both riding in the same direction.
C. Shriram was riding at 7 am and Kabir was riding at 9 am.
D. Shriram was looking through his left eye and Kabir through his right eye.

12.

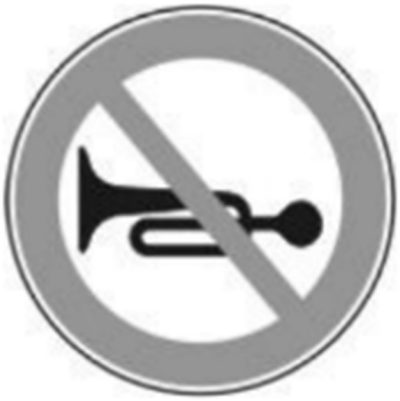

The sign below must be in front of a_____

A. Railway Line

B. Hospital

C. Park

D. Market

13. Which of these can be used to find out how long a day is?

a. 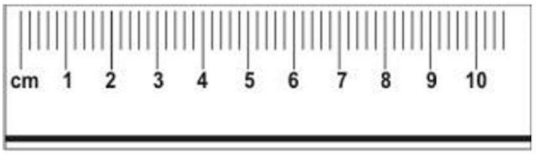

b. 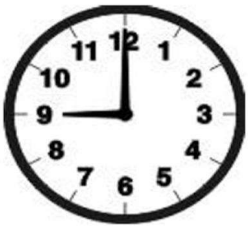

c. 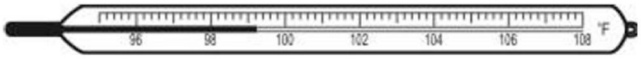

d. 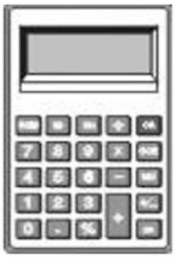

14. Before eating food, we must wash our hands with soap and water so that_____.

A. our hands become nice and soft
B. the food we eat becomes fresh and healthy
C. the germs present in the water are washed away
D. the germs present on our hands are washed away

15. Match the following:

(i)	Sun	[A]	Moving air
(ii)	Wind	[B]	Season
(iii)	Spring	[C]	Keeps changing
(iv)	Weather	[D]	Heats up water from rivers

A. (i - C), (ii - D), (iii - B), (iv - A)
B. (i - D), (ii - A), (iii - B), (iv - C)
C. (i - C), (ii - A), (iii - D), (iv - B)
D. (i - B), (ii - C), (iii - D), (iv - A)

16. A plant was kept in a dark room for 5 days. What will likely happen?

A. It will grow faster
B. It will become very healthy
C. It may stop making food and turn yellow
D. It will start eating insects

17.

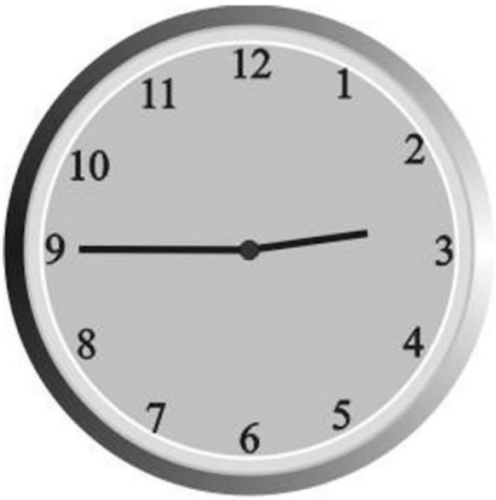

The time shown in the clock is _____.

A. Between 2 and 3 in the afternoon
B. Between 9 and 10 in the morning
C. Between 2 and 3 in the afternoon or in the night
D. Between 9 and 10 in the afternoon or in the night

18.

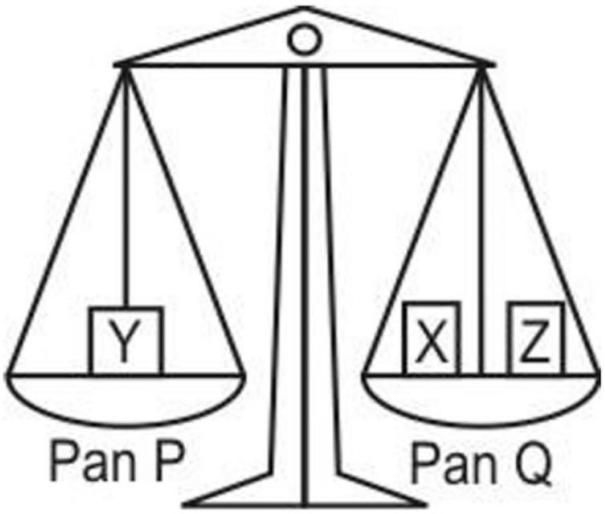

Tarun is weighing some boxes as shown below.

What will happen if 'box Z' is taken away from pan Q?

A. Pan P will go down
B. Pan Q will go down
C. Both Pan P and Pan Q will go down
D. Both Pan P and Pan Q will remain at the same place

19.

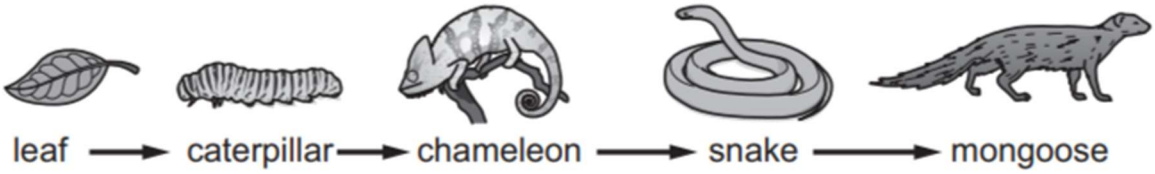

Oliver draws a flow chart.

Who is the producer here?

A. caterpillar	B. chameleon
C. leaf	D. snake

20. Which of the following is NOT a good reason to plant more trees?
   A. They give us oxygen
   B. They make the air dirty
   C. They provide shade and food
   D. They help reduce pollution

21. Which of the following shows responsible use of water?
   A. Using a hose to wash the car every day
   B. Turning off the tap while brushing teeth
   C. Playing in the water during summer
   D. Letting the tap drip overnight

22.

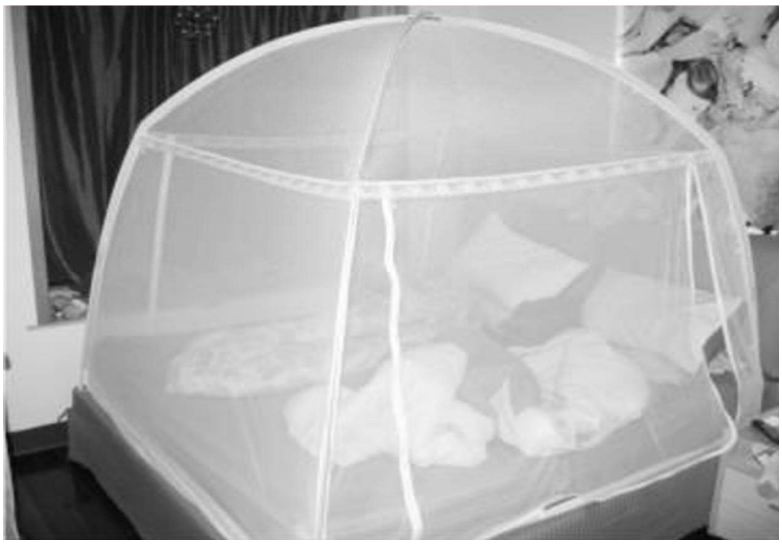

Shown here is a bed. A net-like covering is hanging all around it.

What could be the use of this covering?
   A. to keep out insects
   B. to keep out the light
   C. to keep out the dust
   D. to keep the person warm

23.

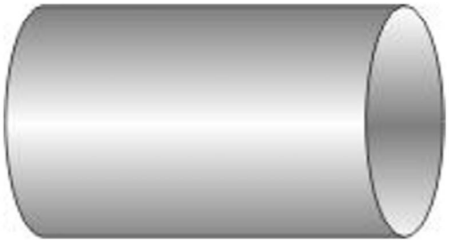

Which of these looks like the shape given below?

A. A ball
B. An ice-cube
C. A chalk piece
D. A light bulb

24. Why is it better to carry a cloth bag while shopping instead of a plastic bag?
A. Cloth bags look nicer
B. Cloth bags are more expensive
C. Plastic bags can be used only once
D. Cloth bags are reusable and do not harm the environment

25. Which of the following animals is correctly matched with where it lives?
A. Cow – Jungle
B. Lion – Farm
C. Dog – House
D. Elephant – City

26.

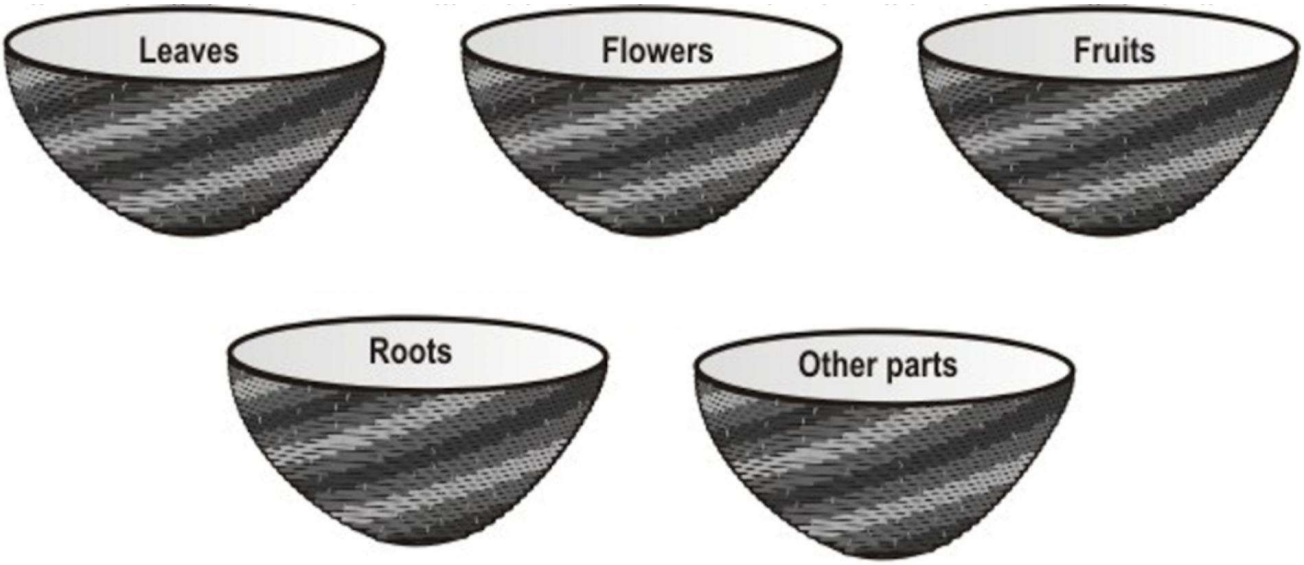

Ramya has made 5 baskets as shown below.

Which of the following would you place in the 'other parts' basket?
A. carrot
B. tomato
C. seeds
D. spinach

27.

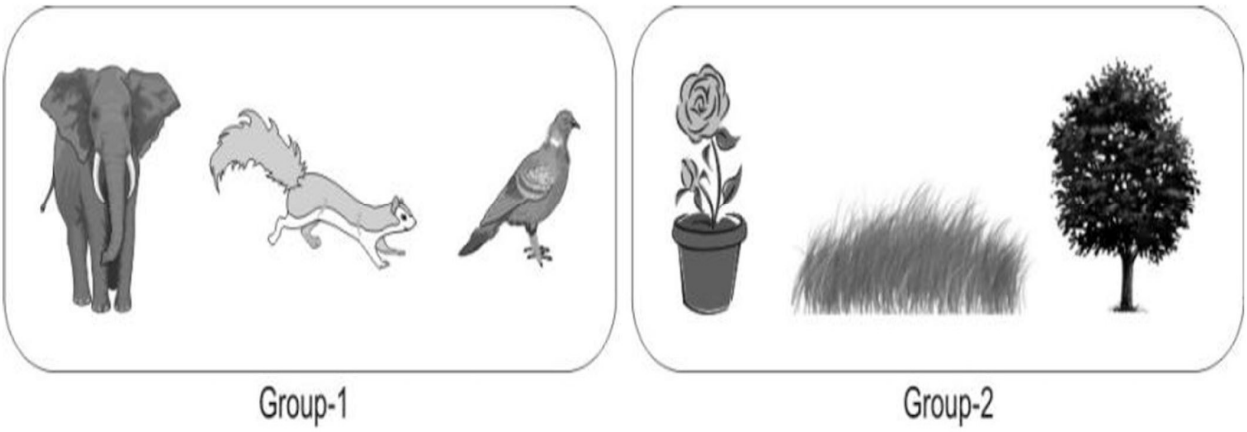

A teacher separated some pictures of living things in the following way:

The teacher has separated them into which of these groups?

A. those that can fly and those that cannot
B. those that are heavy and those that are not
C. those that have four legs and those that do not
D. those that use sunlight to make food and those that do not

28. Which of the following pairs is correctly matched?

A. Roots – Make food
B. Flowers – Absorb water
C. Leaves – Make food
D. Stem – Makes seeds

29. Which of these actions helps in keeping the environment clean?

A. Burning dry leaves
B. Throwing waste in rivers
C. Dumping garbage on the road
D. Segregating dry and wet waste

30.

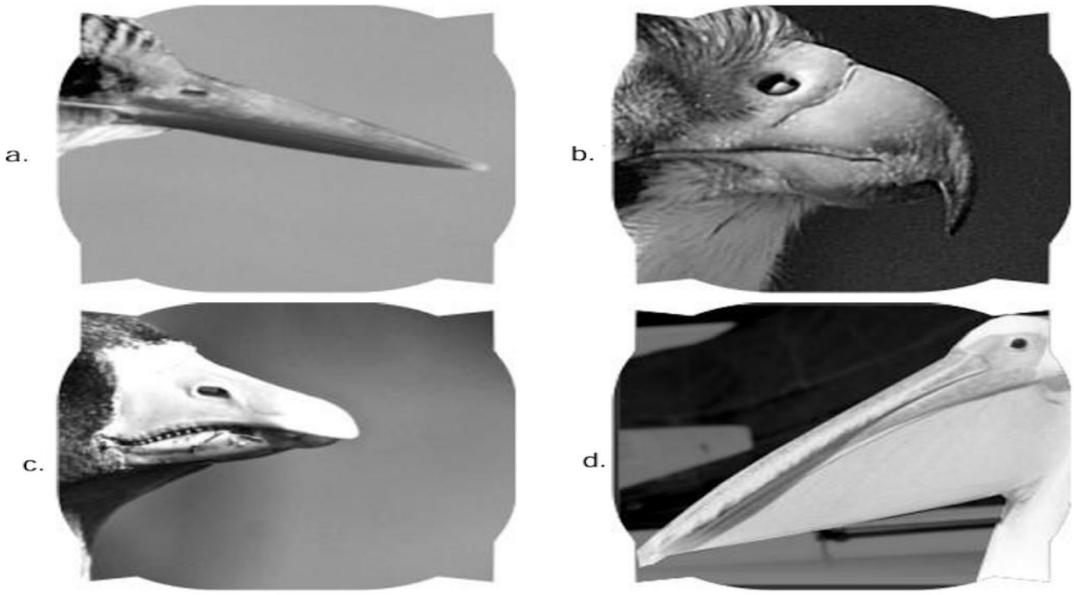

A pelican is a type of bird that eats fish. It fills its beak with lots of water along with the fish. Then, it removes the water and eats the fish.
Which of the following could be a pelican's beak?

31. Penguins live in large groups and sometimes, the young penguins get lost in this crowd. To find them, the mummy penguin and the papa penguin call out to their babies.
Which of these senses is important for the babies to recognize their parents?

A. hearing
B. smell
C. sight
D. taste

32. Plants are important to us because they _____

A. Make the soil dirty
B. Take away oxygen
C. Give us oxygen and food
D. Make noise

33. Riya saw a bird drinking water from a small bowl on her balcony. What does this show?

A. Birds enjoy playing with water
B. Animals can survive without water
C. Birds also need water to live, just like humans
D. Birds like living in houses

34. Manju kept an object near her kitchen stove while she was cooking. After some time, she saw that the shape of the object had changed because of the heat from the stove. What could the object have been made of?

A. glass
B. wood
C. steel
D. wax

35. Dhara and Akshay were going through a book of animal pictures. They saw two animals that eat grass. Which two animals might they have seen?

A. goat and tiger
B. tiger and lion
C. cow and leopard
D. buffalo and goat

36. Some types of transport are given below in jumbled form, select the correct option, which is the most expensive mode of transport?

A. EELAPARON
B. WHSIRCKA
C. SUB
D. LAIR

37. I was carried by pigeons in earlier times to send messages from one place to another. Who am I?

A. Mobile Phone
B. E-mail
C. Letter
D. SMS

38. Cooking gas leaks from a cylinder. How will it be known that gas is leaking?

A. from the special smell the gas has
B. from the colour of the gas
C. from the colour of particles in it
D. drops of liquid will be seen near the gas cylinder

39.

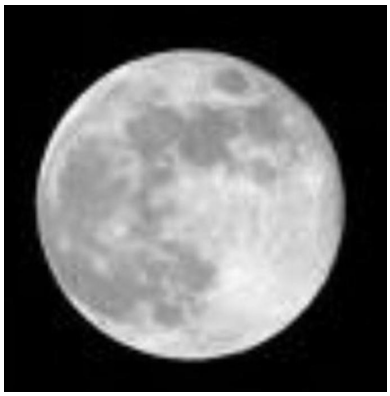

Rohan saw a full moon on Monday.

If he checks three days later, on Thursday, what will the moon look like?

a. 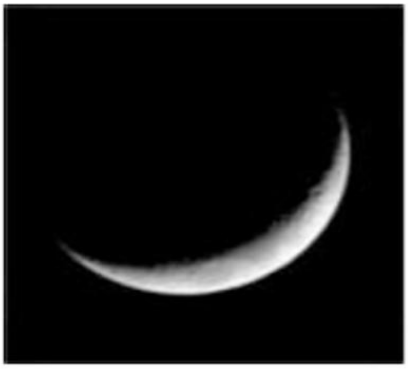

b. 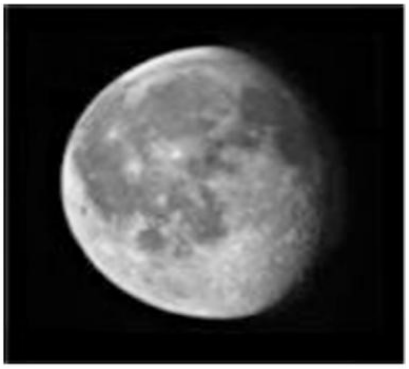

c. 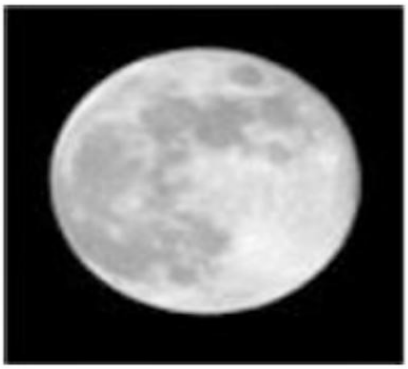

d. 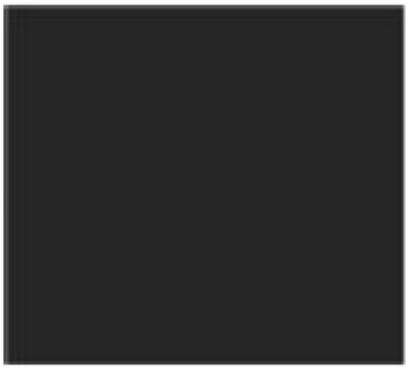

40.

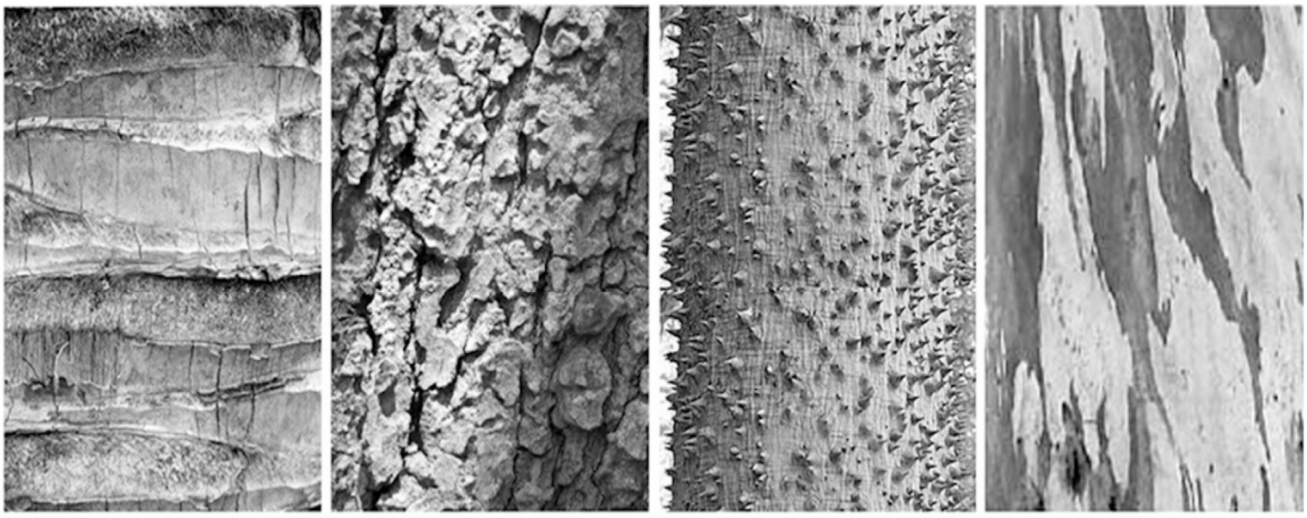

Which of these is a picture of a coconut tree trunk?

a. b. c. d.

41. Changes in the seasons are caused by:

a. Rotation of the Earth around itself
b. Revolution of the Earth around the sun
c. Sunlight and darkness
d. Rotation of the Sun around itself

42.

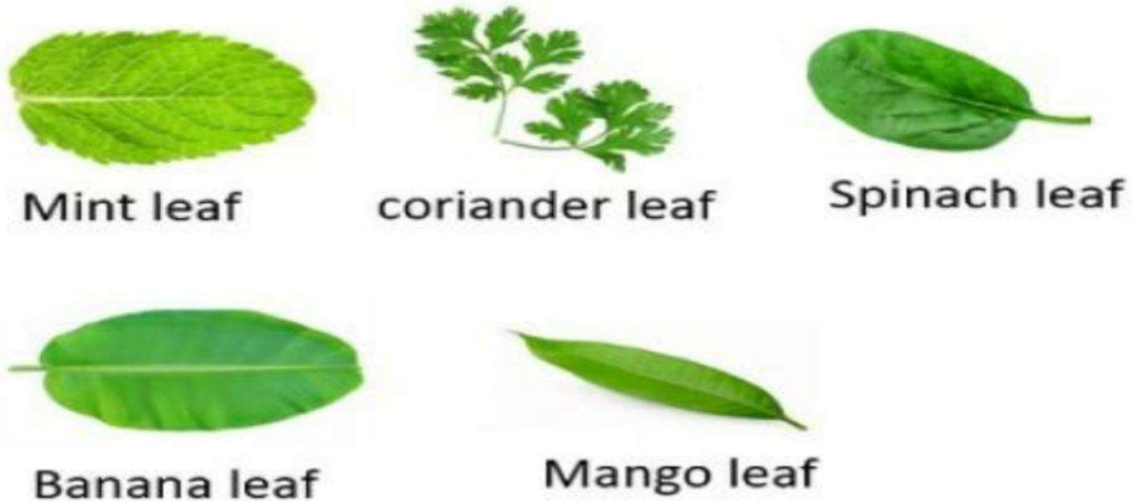

Shown here are different types of leaves.

Which of these leaves are usually eaten by humans?

A. only the spinach leaf
B. only the coriander leaf and the banana leaf
C. only the mint leaf, the coriander leaf and the spinach leaf
D. only the spinach leaf, the mango leaf and the banana leaf

43. Children playing cricket near Kavita's house broke her glass window panes with the ball many times.
So, she changed her glass panes to wooden ones. What will be different in the house when the wooden windows are closed, compared to earlier?

A. the amount of breeze entering
B. the number of flies entering
C. the amount of light entering
D. the amount of dust entering

44. _____ motion will be travelled by a person sitting in a giant wheel.

A. Zig zag
B. Linear
C. Irregular
D. Circular

45. We can send a written message by:

A. Radio
B. Television
C. Fax Machine
D. Piano

46.

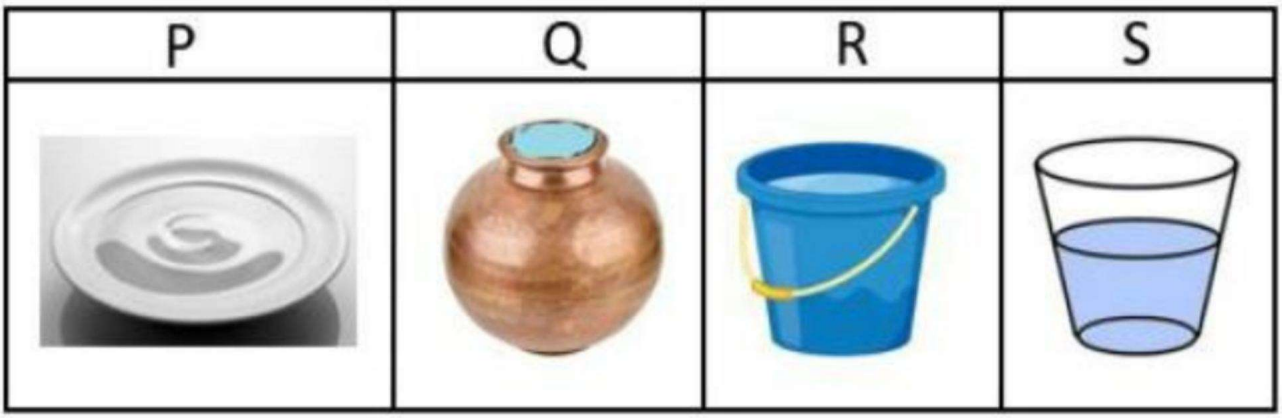

Four containers with water are shown below. In which of them the rate of evaporation will be the fastest?

A. P
B. Q
C. R
D. S

47. The tail of a bird helps it to _____.

A. fly fast
B. change direction
C. fly slow
D. fly high

48. Which statement among the following is not true about land transport?

A. It is the most common means of transport
B. It is the oldest means of transport
C. It includes rail and road transport
D. Water is used as a medium for land transport

49. I work as a speaker as well as a listener at a time and I am used for communication. Who am I?

A. E-mail
B. Fax
C. Telephone
D. Letter

50. Ajay and Vijay were playing a game. Ajay had a box that he had covered with a thick towel. Vijay put his hand into the box and without looking into it, told Ajay there was a ball in the box.
How could he correctly say that there was a ball in the box?

A. from its shape
B. from its size
C. from its weight
D. from its colour

OMR Answer Sheet (EVS)

Name of Student: _____

Class: _____ Section: _____ Subject: _____

1. Ⓐ Ⓑ Ⓒ Ⓓ	17. Ⓐ Ⓑ Ⓒ Ⓓ	34. Ⓐ Ⓑ Ⓒ Ⓓ
2. Ⓐ Ⓑ Ⓒ Ⓓ	18. Ⓐ Ⓑ Ⓒ Ⓓ	35. Ⓐ Ⓑ Ⓒ Ⓓ
3. Ⓐ Ⓑ Ⓒ Ⓓ	19. Ⓐ Ⓑ Ⓒ Ⓓ	36. Ⓐ Ⓑ Ⓒ Ⓓ
4. Ⓐ Ⓑ Ⓒ Ⓓ	20. Ⓐ Ⓑ Ⓒ Ⓓ	37. Ⓐ Ⓑ Ⓒ Ⓓ
5. Ⓐ Ⓑ Ⓒ Ⓓ	21. Ⓐ Ⓑ Ⓒ Ⓓ	38. Ⓐ Ⓑ Ⓒ Ⓓ
6. Ⓐ Ⓑ Ⓒ Ⓓ	22. Ⓐ Ⓑ Ⓒ Ⓓ	39. Ⓐ Ⓑ Ⓒ Ⓓ
7. Ⓐ Ⓑ Ⓒ Ⓓ	23. Ⓐ Ⓑ Ⓒ Ⓓ	40. Ⓐ Ⓑ Ⓒ Ⓓ
8. Ⓐ Ⓑ Ⓒ Ⓓ	24. Ⓐ Ⓑ Ⓒ Ⓓ	41. Ⓐ Ⓑ Ⓒ Ⓓ
9. Ⓐ Ⓑ Ⓒ Ⓓ	25. Ⓐ Ⓑ Ⓒ Ⓓ	42. Ⓐ Ⓑ Ⓒ Ⓓ
10. Ⓐ Ⓑ Ⓒ Ⓓ	26. Ⓐ Ⓑ Ⓒ Ⓓ	43. Ⓐ Ⓑ Ⓒ Ⓓ
11. Ⓐ Ⓑ Ⓒ Ⓓ	27. Ⓐ Ⓑ Ⓒ Ⓓ	44. Ⓐ Ⓑ Ⓒ Ⓓ
12. Ⓐ Ⓑ Ⓒ Ⓓ	28. Ⓐ Ⓑ Ⓒ Ⓓ	45. Ⓐ Ⓑ Ⓒ Ⓓ
13. Ⓐ Ⓑ Ⓒ Ⓓ	29. Ⓐ Ⓑ Ⓒ Ⓓ	46. Ⓐ Ⓑ Ⓒ Ⓓ
14. Ⓐ Ⓑ Ⓒ Ⓓ	30. Ⓐ Ⓑ Ⓒ Ⓓ	47. Ⓐ Ⓑ Ⓒ Ⓓ
15. Ⓐ Ⓑ Ⓒ Ⓓ	31. Ⓐ Ⓑ Ⓒ Ⓓ	48. Ⓐ Ⓑ Ⓒ Ⓓ
16. Ⓐ Ⓑ Ⓒ Ⓓ	32. Ⓐ Ⓑ Ⓒ Ⓓ	49. Ⓐ Ⓑ Ⓒ Ⓓ
	33. Ⓐ Ⓑ Ⓒ Ⓓ	50. Ⓐ Ⓑ Ⓒ Ⓓ